Name: _____ Date: _____

Write your addition number sentence.

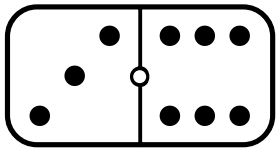 _____ + _____ = _____	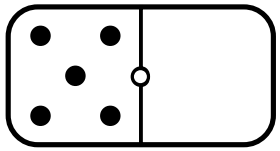 _____ + _____ = _____
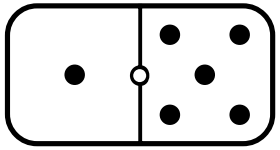 _____ + _____ = _____	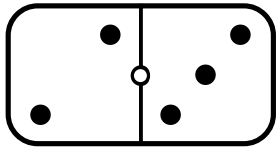 _____ + _____ = _____
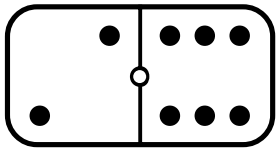 _____ + _____ = _____	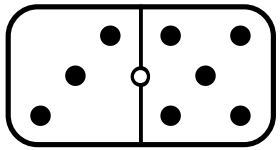 _____ + _____ = _____
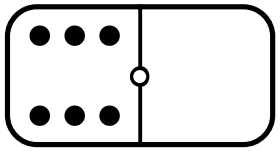 _____ + _____ = _____	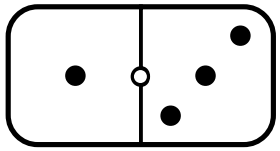 _____ + _____ = _____

Created by: Copyright © 2006 Nifty Gems
Fonts Copyright © Fonts4 Teachers.com